Ma

KEY STAGE 3

TIER 3–5

2004

Mathematics test

Paper 1

Calculator **not** allowed

Please read this page, but do not open your booklet until your teacher tells you to start. Write your name and the name of your school in the spaces below.

First name _____

Last name _____

School _____

Remember

- The test is 1 hour long.
- You **must not** use a calculator for any question in this test.
- You will need: pen, pencil, rubber, ruler, mirror and tracing paper (optional).
- This test starts with easier questions.
- Try to answer all the questions.
- Write all your answers and working on the test paper – do not use any rough paper. Marks may be awarded for working.
- Check your work carefully.
- Ask your teacher if you are not sure what to do.

For marker's use only

Total marks	

QCA/04/1195

Sourced from SATs-Papers.co.uk https://www.SATs-Papers.co.uk

Instructions

Answers

This means write down your answer or show your working and write down your answer.

Calculators

You **must not** use a calculator to answer any question in this test.

1. Fill in the missing numbers.

68 + ... = 100

. . . .
1 mark

20 × ..... = 100

. . . .
1 mark

300 ÷ ..... = 100

. . . .
1 mark

65 × 2 − ..... = 100

. . . .
1 mark

Sourced from SATs-Papers.co.uk

https://www.SATs-Papers.co.uk

2. The tables show information about 5 pupils.

This table shows which school clubs they go to.

School Clubs

	Chess	Drama	French	Maths
Ann	✗	✓	✓	✗
Mike	✗	✓	✓	✗
Paul	✗	✗	✗	✓
Sule	✓	✗	✓	✓
Tamsin	✗	✓	✗	✗

This table shows how many pets they have.

Pets

	Cats	Dogs	Mice	Parrots	Snakes
Ann	0	1	0	0	0
Mike	0	0	3	0	2
Paul	2	0	2	2	0
Sule	1	0	0	0	0
Tamsin	1	2	0	2	0

Sourced from SATs-Papers.co.uk

https://www.SATs-Papers.co.uk

Use the tables to answer these questions.

(a) How many of the pupils go to the French Club?

. . . . . .

. . . .
1 mark

(b) Which club does Tamsin go to?

. . . . . .

. . . .
1 mark

(c) Who has the greatest number of pets?

. . . . . .

. . . .
1 mark

(d) One pupil said:

When I was at French Club last night, my cat had kittens.

Who is the only pupil that could have said this?

. . . . . .

. . . .
1 mark

Sourced from SATs-Papers.co.uk

https://www.SATs-Papers.co.uk

3.

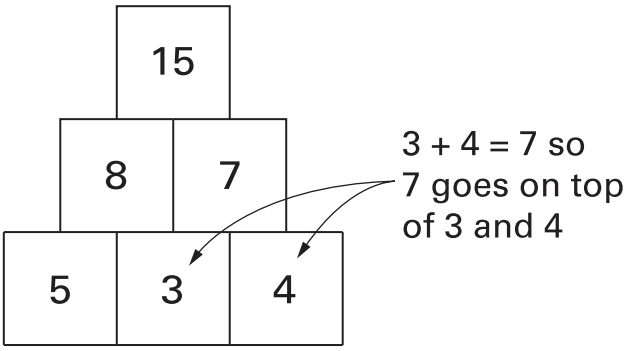

This question is about number pyramids.

You **add two numbers** to work out the number that goes on top of them.

(a)

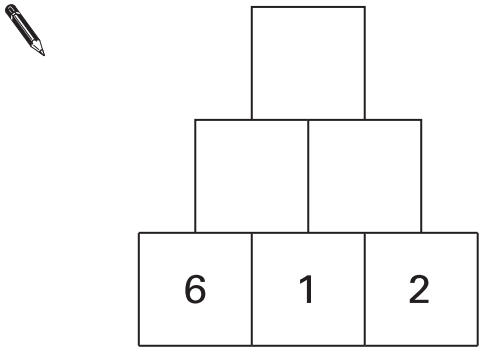

Complete the number pyramid below.

. . . .
1 mark

(b)

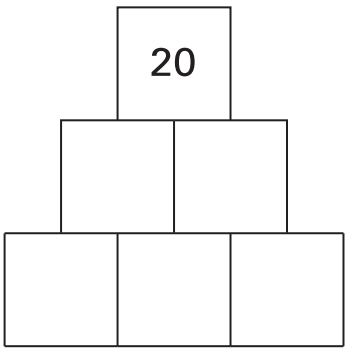

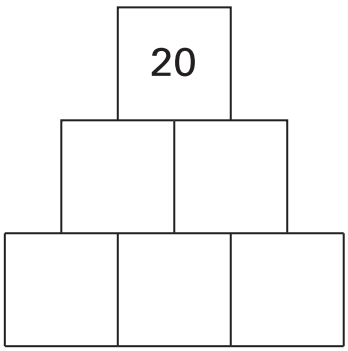

Complete the number pyramid below in two **different** ways.

. . . .
1 mark

. . . .
1 mark

Sourced from SATs-Papers.co.uk
https://www.SATs-Papers.co.uk

4.

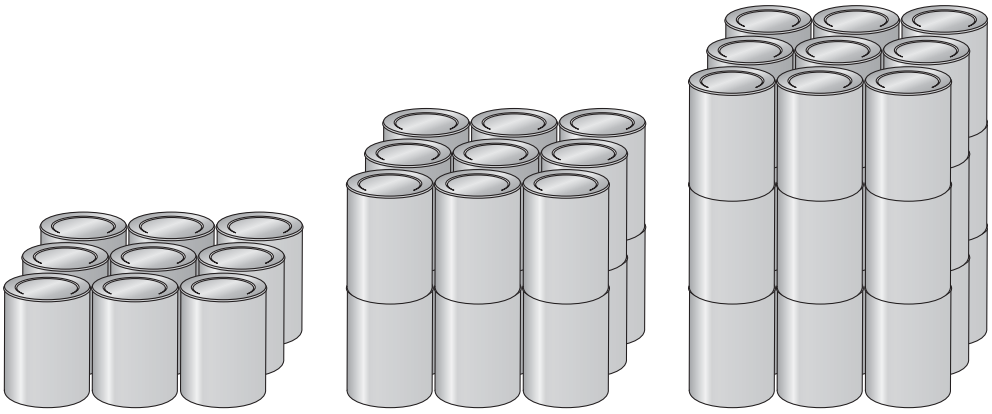

(a) A shopkeeper stacks tins.

In each layer there are the same number of tins.

How many tins are in each stack below?

. . . .

1 mark

(b)

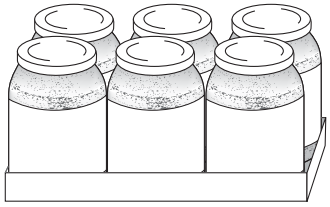

The shopkeeper stacks jars in layers.

Each layer looks like this.

How many jars will be in the stack when it is **5 layers** high?

. . . .

1 mark

(c) The shopkeeper stacks **30 boxes** in layers.

In each layer there are **5** boxes.

How many layers high is the stack?

. . . .

1 mark

Sourced from SATs-Papers.co.uk

https://www.SATs-Papers.co.uk

5. (a) Add together 147 and 376

. . . . . .

. . . .
1 mark

(b) Subtract 36 from 218

. . . . . .

. . . .
1 mark

(c) Multiply 49 by 3

. . . . . .

. . . .
1 mark

(d) Divide 160 by 4

. . . . . .

. . . .
1 mark

Sourced from SATs-Papers.co.uk

https://www.SATs-Papers.co.uk

6. There are **seven different ways** to make **8p** with coins.

Complete the table to show the seven ways to make 8p.

Two have been done for you.

Number of **5p** coins	Number of **2p** coins	Number of **1p** coins
0	0	8
0	1	6

. . . .

. . . .

. . . .

3 marks

Sourced from SATs-Papers.co.uk

https://www.SATs-Papers.co.uk

7.

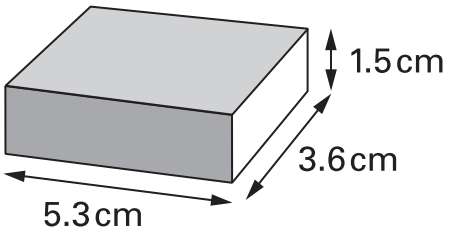

The diagram shows a matchbox.

Its length is 5.3 cm. Its width is 3.6 cm. Its height is 1.5 cm.

Not drawn accurately

(a)

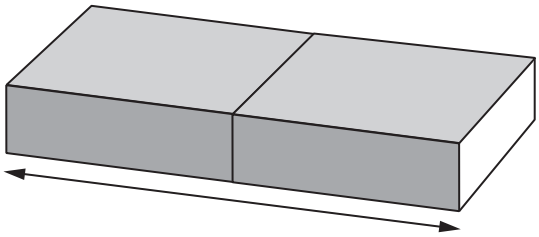

I join **two** matchboxes in different ways.

Fill in the missing values.

length = cm

. . . .
1 mark

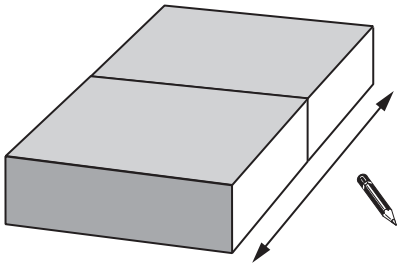

width = cm

. . . .
1 mark

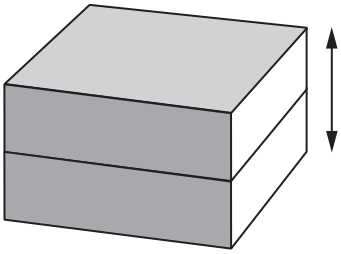

height = cm

. . . .
1 mark

Sourced from SATs-Papers.co.uk
https://www.SATs-Papers.co.uk

(b)

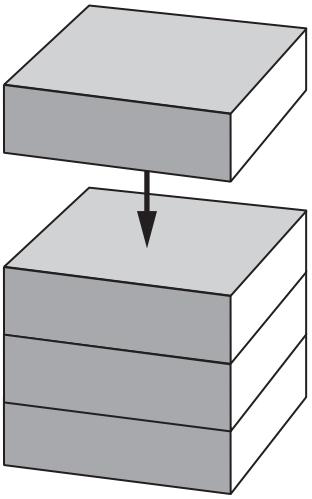

I start joining matchboxes like this:

How many matchboxes will be in the pile when its height is **12 cm**?

. . . . . .

. . . .
1 mark

Sourced from SATs-Papers.co.uk
https://www.SATs-Papers.co.uk

8.

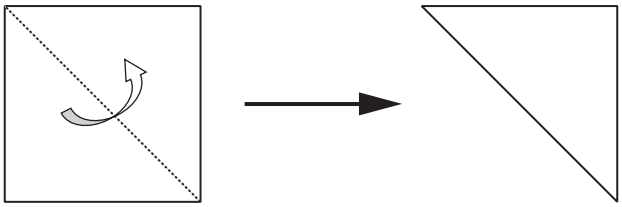

When you fold a **square** along a diagonal, you see a triangle.

(a) What do you see when you fold a **rectangle** along a diagonal?

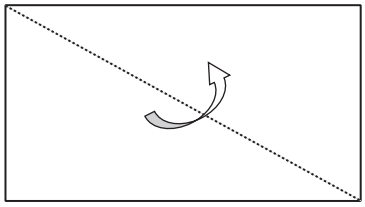

Ring the correct answer below.

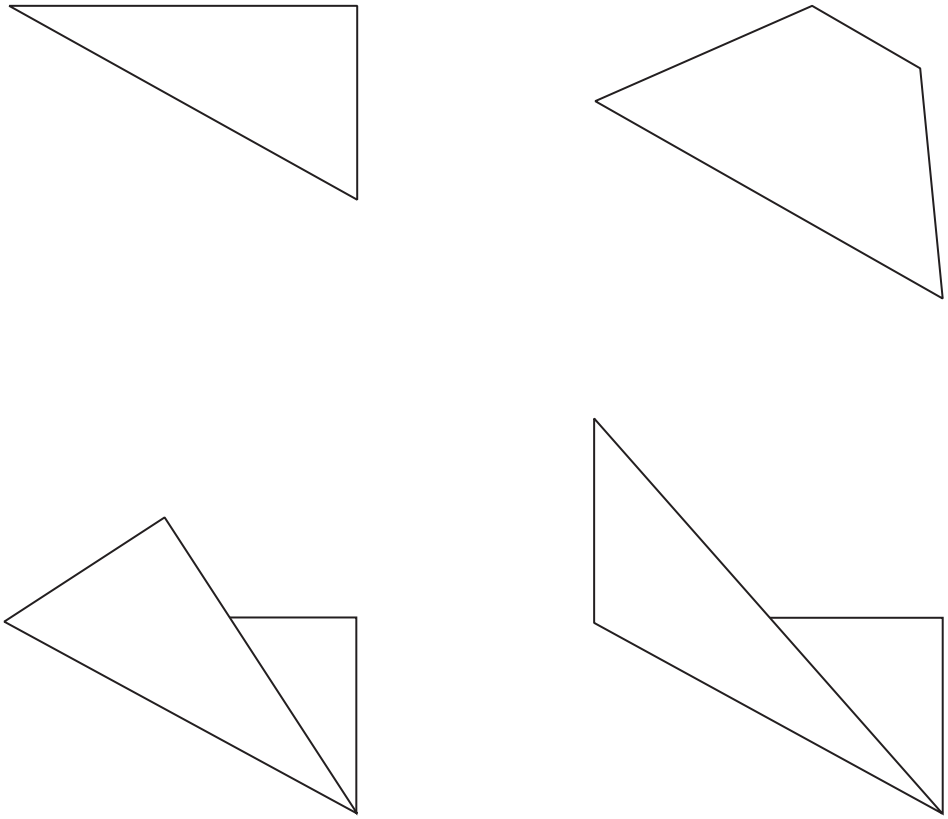

. . . .
1 mark

Sourced from SATs-Papers.co.uk https://www.SATs-Papers.co.uk

(b)

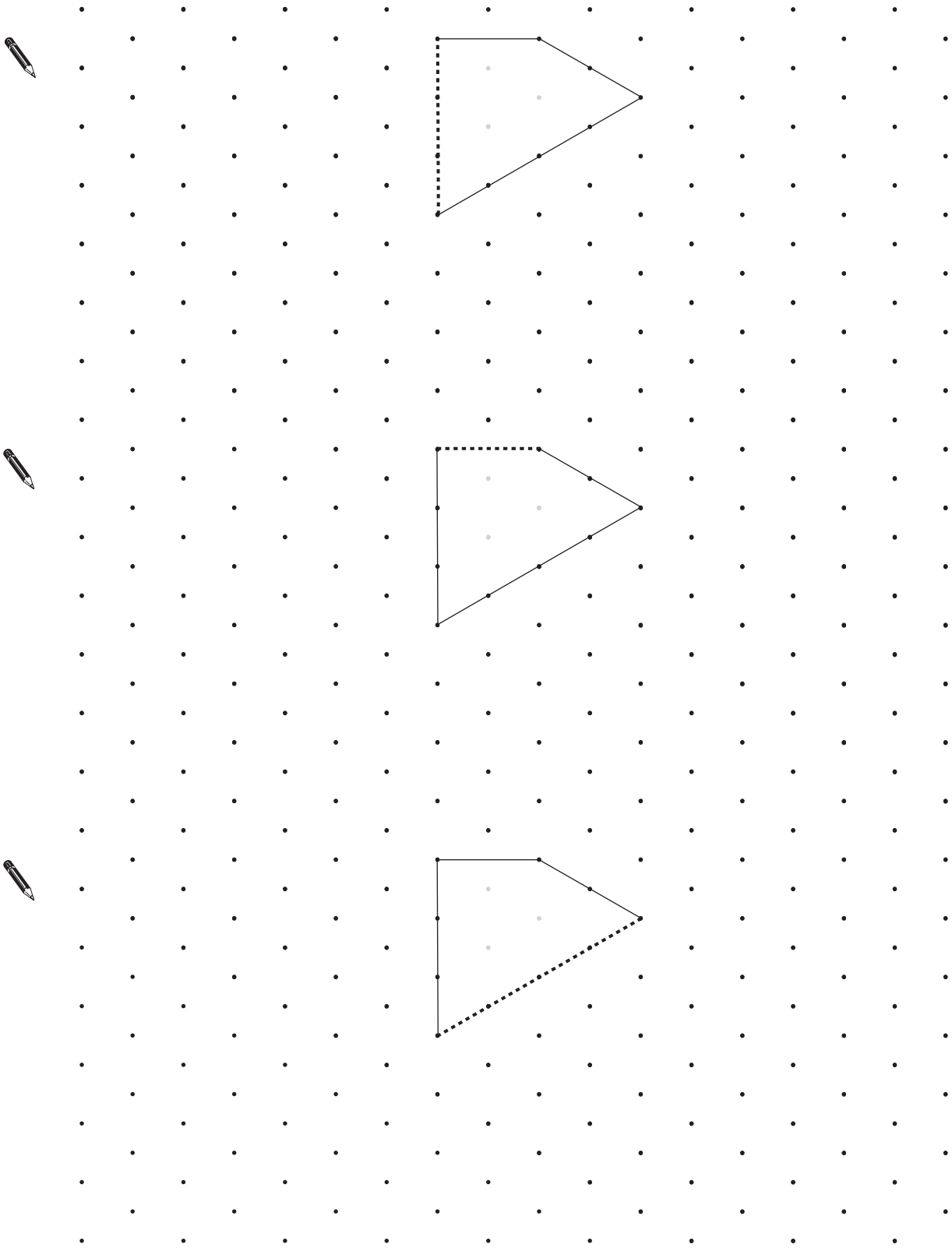

Three different shapes are folded along a line of symmetry.

For each shape, the **dashed line** is the **fold line**.

For each shape, draw what the shape looked like **before** it was folded.

1 mark

1 mark

1 mark

Isometric grid

Sourced from SATs-Papers.co.uk

https://www.SATs-Papers.co.uk

9. I buy a widescreen television costing **£1290**

I pay **£900 now**, then
I pay the rest of the money in **3 equal payments**.

How much is each payment?

Show your working.

£

. . . .

. . . .
2 marks

10.

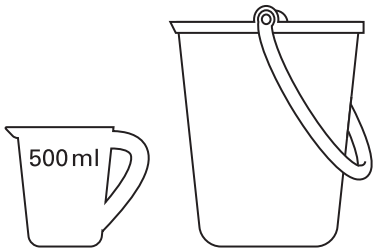

Steve needs to put **1 litre** of water in a bucket.

He has a **500 ml** jug.

Explain how he can measure 1 litre of water.

. . . .
1 mark

Sourced from SATs-Papers.co.uk
https://www.SATs-Papers.co.uk

11.

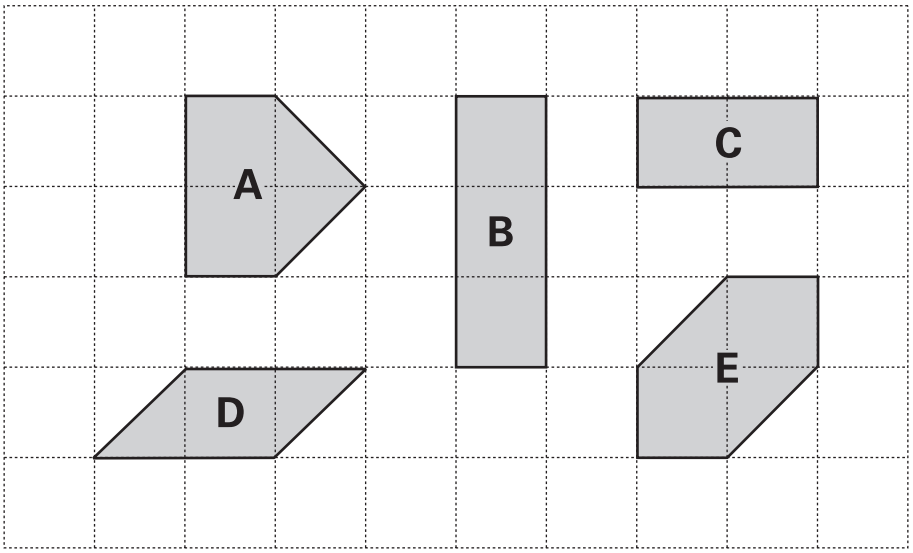

The diagram shows some shapes on a 10 by 6 square grid.

(a) Which **two** shapes have the **same area** as shape **A**?

. . . . . .

1 mark

(b) Which **two** shapes have the **same perimeter** as shape **A**?

. . . . . .

1 mark

(c) How many of shape **C** would you need to cover a 10 by 6 square grid?

. . . . . .

1 mark

Sourced from SATs-Papers.co.uk

https://www.SATs-Papers.co.uk

12.

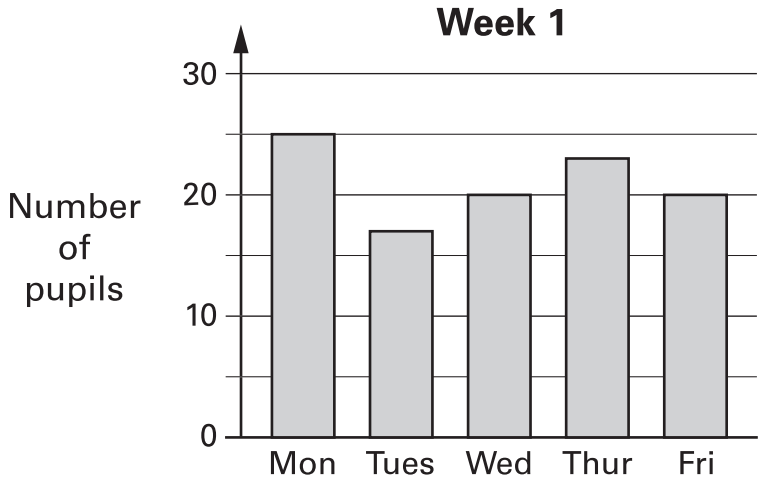

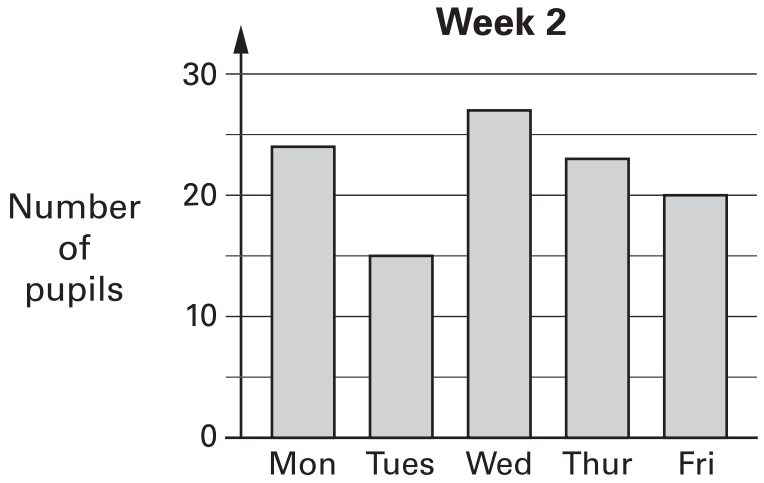

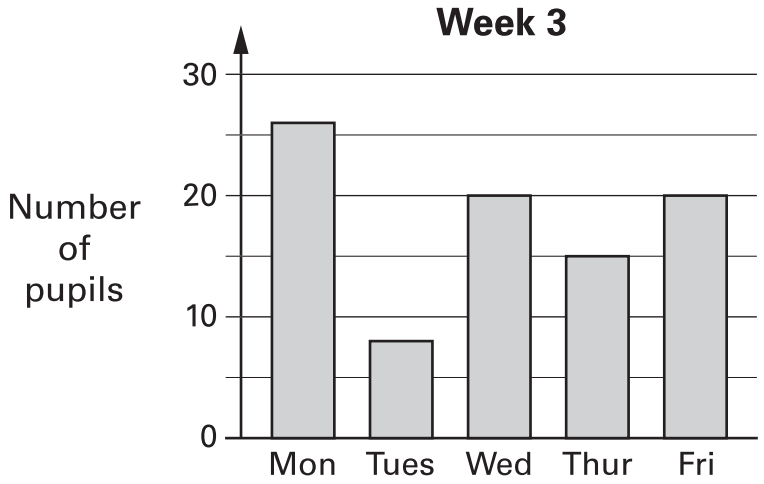

The bar charts show how many pupils went to a maths club.

Sourced from SATs-Papers.co.uk
https://www.SATs-Papers.co.uk

Is each statement below true or false,
or is there not enough information to tell?

Tick (✓) the correct box.

(a) In each of these weeks, the day with the **most pupils** was **Monday**.

☐ True ☐ False ☐ Not enough information

Explain your answer.

1 mark

(b) In each of these weeks, the **same number** of pupils went to the club on **Friday**.

☐ True ☐ False ☐ Not enough information

Explain your answer.

1 mark

(c) In each of these weeks, the **same pupils** went to the club on **Friday**.

☐ True ☐ False ☐ Not enough information

Explain your answer.

1 mark

Sourced from SATs-Papers.co.uk https://www.SATs-Papers.co.uk

13.

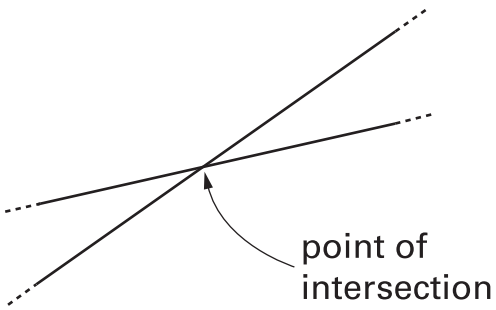

The diagram shows two straight lines.

Where the lines **cross** is called a **point of intersection**.

(a) Draw **three** straight lines that have only **one** point of intersection.

. . . .
1 mark

(b) Now draw **three** straight lines that have **three** points of intersection.

. . . .
1 mark

(c) **Three** straight lines have exactly **two** points of intersection.

Complete the sentence below.

Two of the lines must be .....

. . . .
1 mark

Sourced from SATs-Papers.co.uk

https://www.SATs-Papers.co.uk

14.

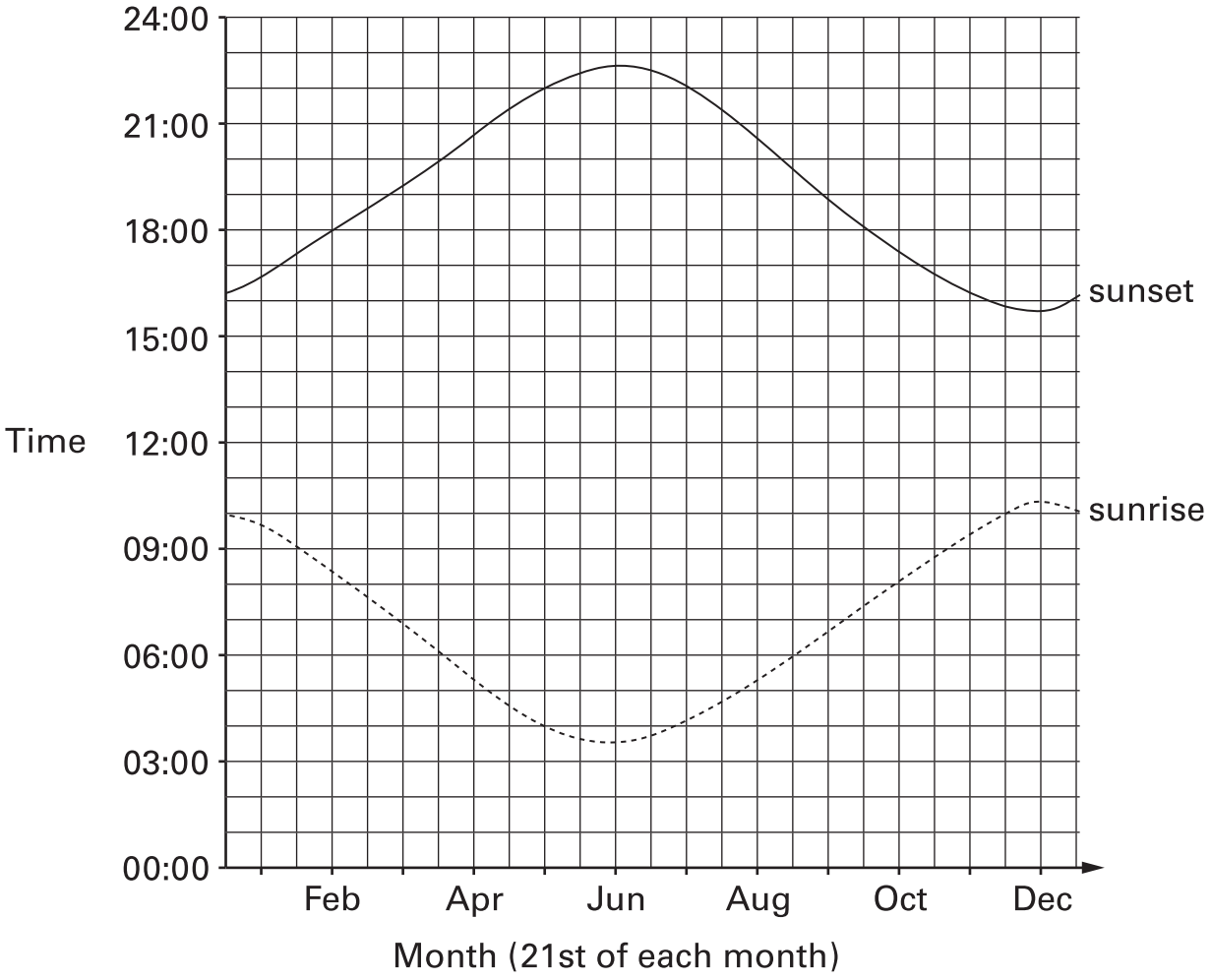

The graph shows at what **time** the sun rises and sets in the American town of Anchorage.

The day with the **most** hours of daylight is called the longest day.

Fill in the gaps below, using the information from the graph.

The **longest day** is in the month of .....

On this day, there are about ..... hours of daylight.

The **shortest day** is in the month of .....

On this day, there are about ..... hours of daylight.

3 marks

Sourced from SATs-Papers.co.uk https://www.SATs-Papers.co.uk

15.

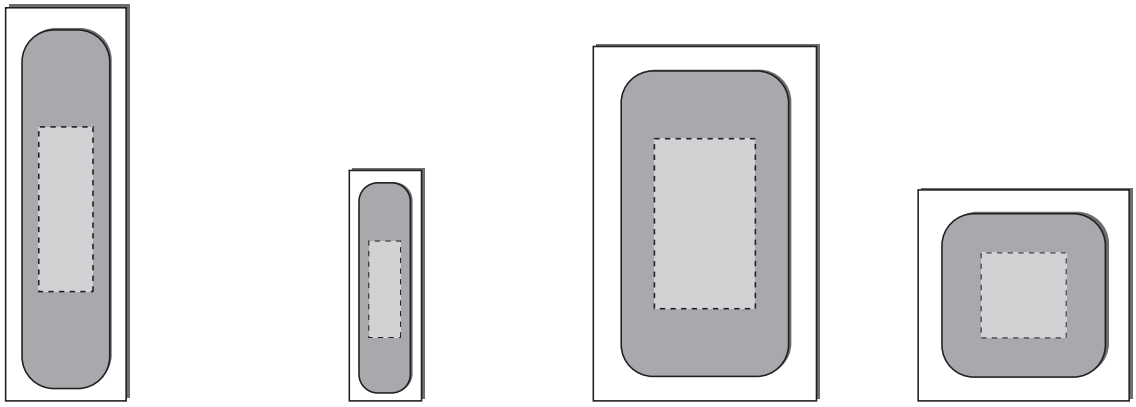

I buy a box of different size plasters.

Assume each plaster is equally likely to be the top plaster inside the box.

16 plasters of **size A** | **16** plasters of **size B** | **2** plasters of **size C** | **1** plaster of **size D**

Altogether there are **35** plasters.

I take the top plaster from inside the box.

(a) What is the probability that the plaster is of **size D**?

. . . .
1 mark

(b) What is the probability that the plaster is of **size A**?

. . . .
1 mark

(c) What is the probability that the plaster is **not** of **size A**?

. . . .
1 mark

Sourced from SATs-Papers.co.uk https://www.SATs-Papers.co.uk

16.

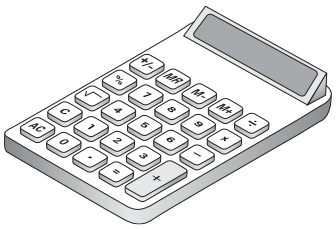

You can buy a new calculator for **£1.25**

In 1979 the same type of calculator cost **22 times** as much as it costs now.

How much did the same type of calculator cost in 1979?

Show your working.

£

2 marks

Sourced from SATs-Papers.co.uk

https://www.SATs-Papers.co.uk

17.

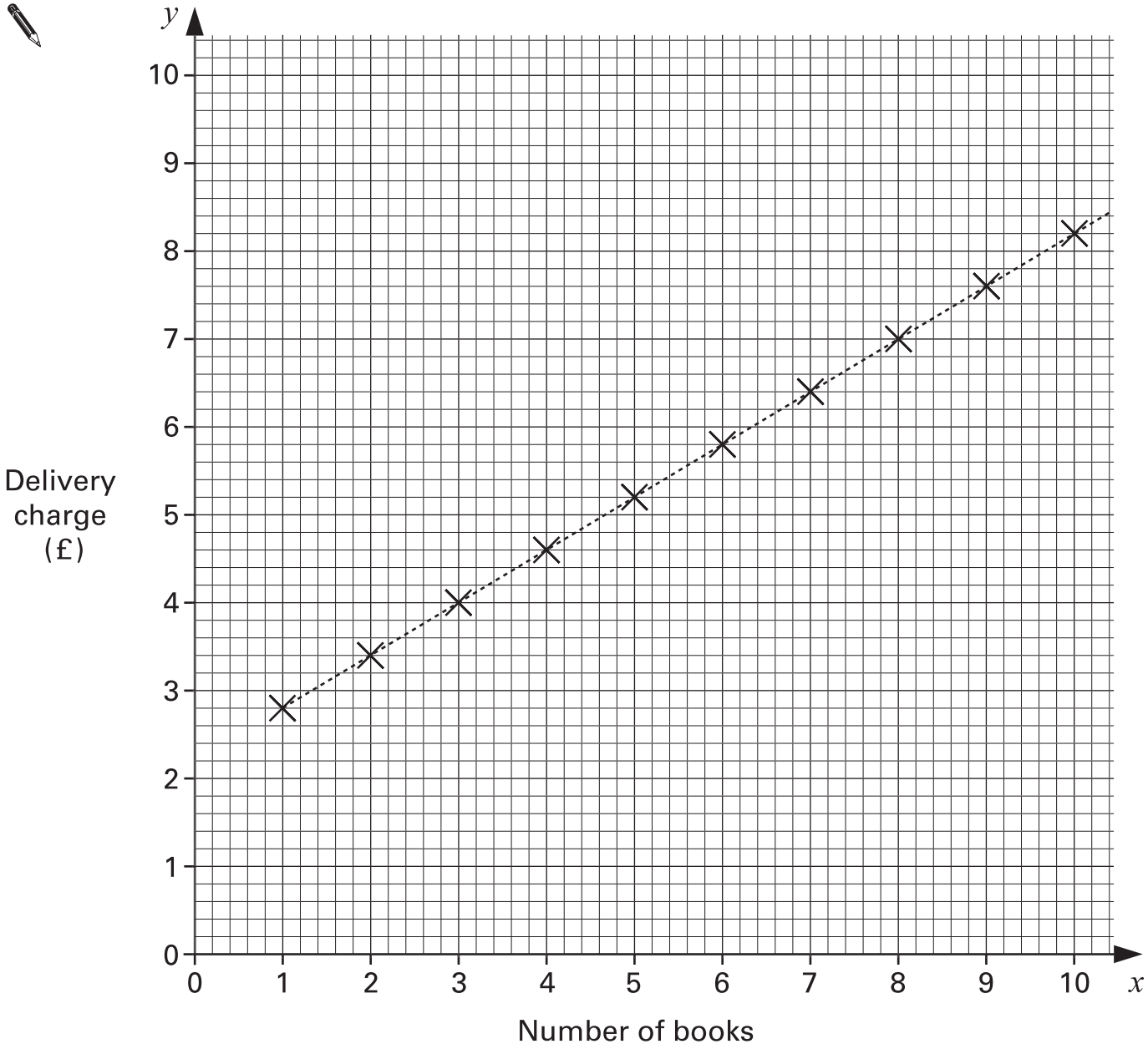

A company sells books using the internet.

The graph shows their delivery charges.

Sourced from SATs-Papers.co.uk
https://www.SATs-Papers.co.uk

(a) Use the graph to fill in the values in this table.

Number of books	Delivery charge (£)
8	
9	

1 mark

(b) For every extra book you buy, how much more must you pay for delivery?

..... p

1 mark

(c) A second company sells books using the internet.

Its delivery charge is **£1.00 per book**.

On the graph opposite, draw a line to show this information.

1 mark

(d) Complete the sentence.

Delivery is cheaper with the **first** company

if you buy at least ..... books.

1 mark

Sourced from SATs-Papers.co.uk https://www.SATs-Papers.co.uk

18. One way to make a magic square is to substitute numbers into this algebra grid.

$a + b$	$a - b + c$	$a - c$
$a - b - c$	a	$a + b + c$
$a + c$	$a + b - c$	$a - b$

(a) Complete the magic square below using the values

a = 10 **b = 3** **c = 5**

		5
	10	
15		

. . . .

. . . .

2 marks

Sourced from SATs-Papers.co.uk

https://www.SATs-Papers.co.uk

(b) Here is the algebra grid again.

$a + b$	$a - b + c$	$a - c$
$a - b - c$	a	$a + b + c$
$a + c$	$a + b - c$	$a - b$

I use **different values** for a, b and c to complete the magic square.

20	21	7
3	16	29
25	11	12

What values for a, b and c did I use?

a = ... b = ... c = ...

2 marks

Sourced from SATs-Papers.co.uk https://www.SATs-Papers.co.uk

19. Look at this diagram.

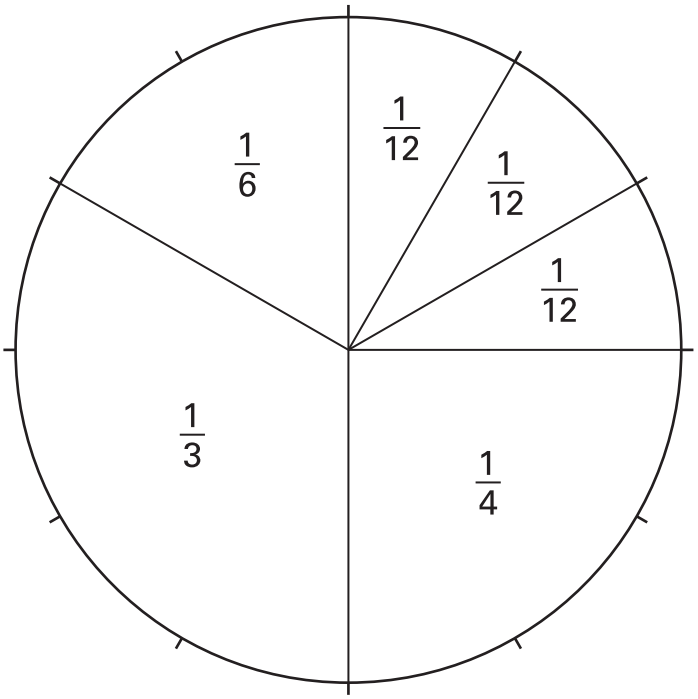

The diagram can help you work out some fraction calculations.

Calculate

$\frac{1}{12} + \frac{1}{4} =$ . . . . 1 mark

$\frac{1}{3} + \frac{1}{4} =$ . . . . 1 mark

$\frac{1}{3} - \frac{1}{6} =$ . . . . 1 mark

Sourced from SATs-Papers.co.uk https://www.SATs-Papers.co.uk

END OF TEST

Sourced from SATs-Papers.co.uk
https://www.SATs-Papers.co.uk

© Qualifications and Curriculum Authority 2004
QCA/Key Stage 3 Team, 83 Piccadilly, London W1J 8QA
Sourced from SATs-Papers.co.uk https://www.SATs-Papers.co.uk